Name: Date:

Dino Subtraction

Directions: Write subtraction sentences to match the pictures in each box.

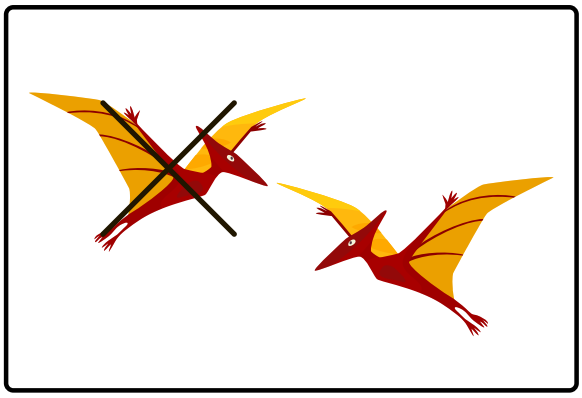

☐ − ☐ = ☐

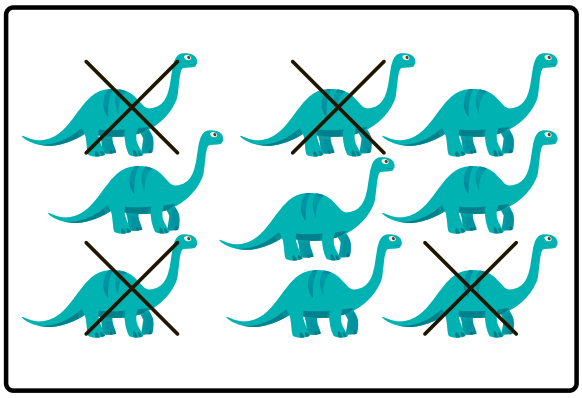

☐ − ☐ = ☐

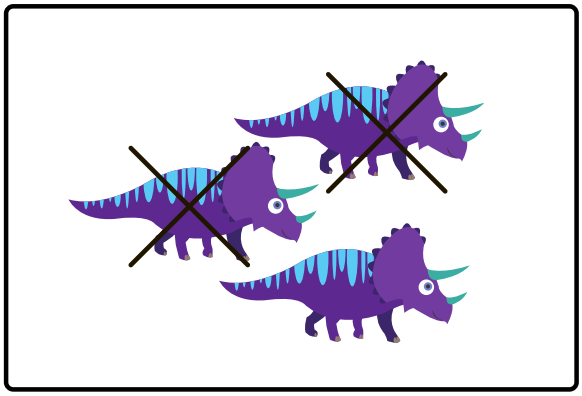

☐ − ☐ = ☐